Total No. of printed pages:12

Atomic Energy Education Society

Annual Examination - 2018-19

Class : III **Time: 3 Hours**

Subject : English **Marks : 80**

To be filled by the student

Student's Name : _____

Name of the School : _____

Class / Sec : _____ Roll No : _____

Date of Examination : _____

To be filled by the teacher

Invigilator's Sign : _____

Examiner's Sign : _____

Marks Obtained : _____

Checker's Sign : _____

General Instructions:

1. Marks for questions are indicated against each.
2. Read each question carefully and answer neatly.
3. Ensure that questions for each section are answered.
4. On completion of the Exam, the student must hand over the answer sheet to the invigilator in the Exam room.
5. The student should ensure that the Answer sheet is not damaged or folded.

Section A (Reading)- 20 marks

Q.1. Read the passages given below and answer the questions.

Once upon a time there was a small hill .A path went up the hill. It went through thick and lovely woods of pine and fir trees. People often walked on it to a holy place.

One day when the sun shone high in the sky, many people were seen climbing up the hill. They were climbing slowly and carefully. A girl also climbed the hill with them. Her name was Meena. Meena was twelve years old.

A.1. Choose the correct answers. **(2X1=2)**

i) A _____ went up the hill. (road/ bridge /path)

ii) They were climbing slowly and _____.

(carefully/nicely /happily)

A.2. The opposite of **small** is _____. **(1)**

A.3. The past tense of **shine** is _____. **(1)**

A.4. How old was Meena?

_____ **(1)**

Q.2.There was a mother tiger and her small tiger cub.They lived near a river in a shady jungle. When the sky was dark, the mother tiger hunted for deer and pig. The tiger cub stayed close by his mother's side.

If the moon was bright the mother tiger lay down and waited for the dawn. She twitched the tip of her tail, and the tiger cub pounced on her tail again and again. One night the mother tiger was tired. The tiger cub saw a tiny frog. He chased the frog and caught it.

B.1.Fill in the blanks from the passage. **(3x1=3)**

i)The tigers lived near a _____ in a jungle.

a) pond b) river c) lake

ii) The mother tiger hunted when the sky was _____.

a) dark b) light c) bright

iii)The mother tiger hunted for deer and _____.

a) dog b) pig c) cat

B.2. From the passage, pick and write the opposite of the word '**far**'. **(1)**

Ans. _____

B.3. Who pounced on mother tiger's tail? **(1)**

Ans. _____

Q. Read the following unseen passage and answer the given questions.

Once in a jungle there lived a dog and a fox. One day they saw a rabbit. The fox wanted to kill the rabbit. They decided to kill the rabbit and eat it. The fox asked the dog to catch the rabbit.

So the dog ran after the rabbit. But the rabbit was too fast for the dog. The fox made fun of his friend .He said, "You are not a good hunter."

To this the dog replied, "I ran after the rabbit to kill it. The rabbit ran for its life. One who runs for one's life can run really fast .So you please understand the fact before making fun of me."

The fox realized his mistake and apologized.

C.1. Tick the correct answer. **(2x1=2)**

a) The fox wanted to eat the _____.

i) dog ii) bird iii) rabbit

b) One who runs for _____ can run really fast.

i) life ii) friend iii) food

C.2. Fill in the gaps . **(2x1=2)**

a) The fox wanted to make _____ of his friend.

b) The past tense of **make** is _____.

C.3. Write true or false. **(2x1=2)**

a) The dog and the fox saw a rabbit. _____

b) The fox did not realize his mistake. _____

C.4. Complete the sentence based on the passage. **(1)**

One who runs for one's life _____.

C.5. Write one word from the passage for- **(3x1=3)**

a) person who kills animals _____

b) word that express regret _____

c) opposite of '**slow**' _____

Section-B (Textual Questions) - 10 marks

Q.3. Answer the following in one word or one sentence: (2x1=2)

i. Why does the washer man bring the donkeys?

_____

ii. Why was Meena carrying her brother?

_____

Q.4. Answer the following questions. (4x2=8)

i) Why is the camel called the ship of the desert?

_____

_____

ii) What sounds do you hear on the road in the morning?

_____

_____

iii) In the poem 'My Silly Sister', when does the baby laugh?

_____

_____

iv) Why do boys and girls have most of the fun?

_____

_____

Section C (Creative Writing) -10 marks

Q.5.Write five sentences about camel using the words given below. (5 marks)

ship, store, water, hump, leaves, padded

_____

_____

_____

_____

_____

_____

_____

_____

_____

Q.6.

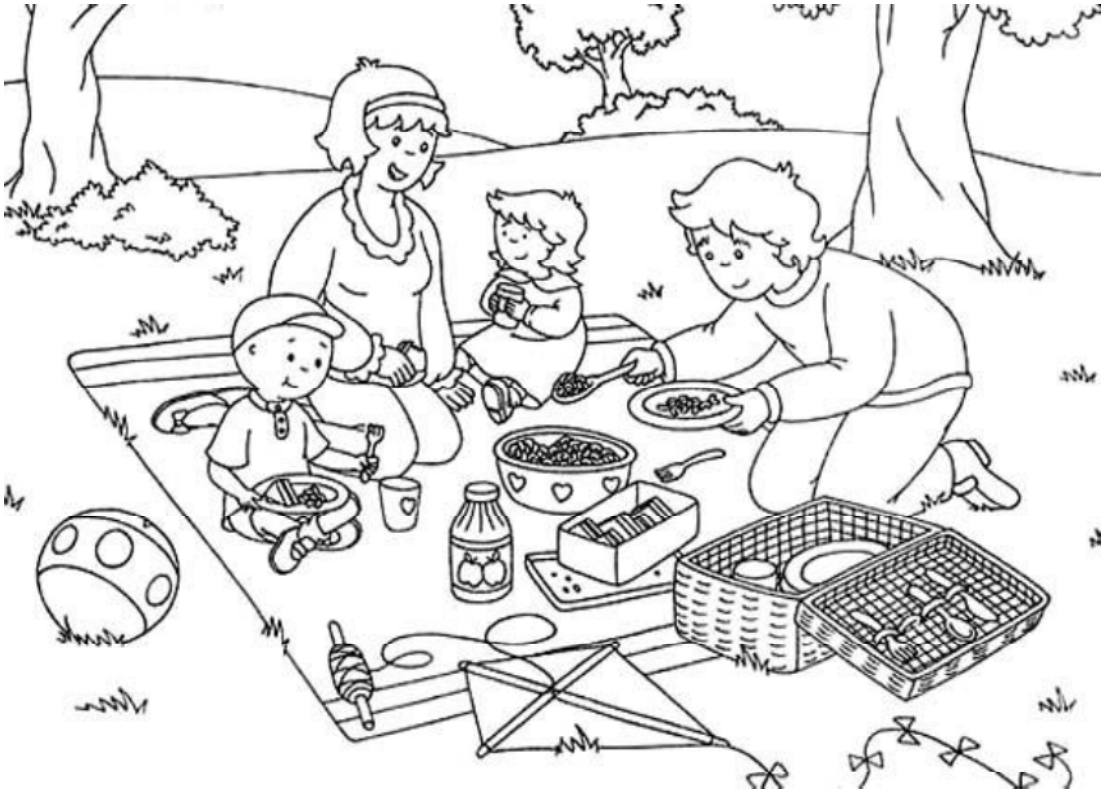

Look at the given picture and write five sentences on it. (5 marks)

_____

_____

_____

_____

_____

_____

_____

_____

_____

_____

_____

Section-D (Grammar) -15 marks

Q.7. Choose the correct option and write : (1X10=10)

i) There are many _____ in the basket.

a) mango b) baby c) mangoes d) potato

ii A _____mends our shoes.

a) teacher b) cobbler c) barber d) moo

iii) The rabbit lives in a _____. .

a) sty b) burrow c) herd d) bunch

iv) The class is very _____ today.

a) sand b) quiet c) find d) quite

v) Eyes are for blinking as heads are for _____.

a) talking b) stretching c) nodding d) Grass

vi) The children are playing in the field. _____ are very happy.

a) small b) they c) black d) them

vii) I_____ hot milk .

a) tip b) sip c) lip d) them

viii) The tea is hot but water is _____

a) hold b) cold c) bold d) fold

ix) The lion is big but the ant is _____

a) large b) huge c) small d) park

x) Monkeys have long _____

a) tales b) tails c) tials d) tiails

Q.8. Fill in the blanks with can / cannot **(2x1=2)**

i) A fish _____ swim in water.

ii) A camel _____fly in the sky.

Q.9. Construct Sentences **(2)**

i. ate - _____

ii. eight - _____

Q.10. Reorder the words and write a meaningful sentence. **(1)**

i) the hill / went/ a / up /path

_____

Section-E(Vocabulary) -10 marks

Q.11. Match the words with their opposites. **(4x1=4)**

never	short
tall	happy
hot	always
sad	cold

Q.12. Add –ful to make new words as shown in the example. **(2x1=2)**

play-playful

i) beauty- _____ ii) care- _____

Q.13. Make a meaningful word. **(2x1=2)**

i) g i t e r-_____

ii) s e m o u-_____

Q.14. Write one word for the following **(2x1=2)**

i) travellers in a public vehicle- _____

ii) to jump into water and swim-_____

Section F (Spelling)- 10 marks

Q.15. Circle the word with correct spelling. **(3x1=3)**

i) brother bruther brther brther

ii) squrrel squirel squirrel sqirrel

iii) cught caught cought coght

Q.16. Fill in the blanks with letters to make correct words. **(2x1=2)**

i) mil__i__ n

ii) wig__l___

Q.17. Correct the wrongly spelt words and write in the space given.(3x1=3)

i) runing-_____

ii) vegetebles- _____

iii) quikly- _____

Q.18.Choose the correct word and fill in the blank. **(2x1=2)**

i) She could not _____ (hear/ here) properly.

ii) I don't _____ him. (no/know)

SECTION -G (HANDWRITING)

Q.19. Write the story given below in neat and clean handwriting. (5)

A wolf carried off a lamb. The lamb said, "I know you are going to eat me, but before you eat me I would like to hear you play the flute. I have heard that you can play the flute better than anyone else, even the shepherd himself." The wolf was so pleased at this that he took out his flute and began to play. When he had done, the lamb insisted him to play once more and the wolf played again. The shepherd and the dogs heard the sound, and they came running up and fell on the wolf, and the lamb was able to get back to the flock.

परमाणु ऊर्जा शिक्षण संस्था

अणुशक्तिनगर, मुंबई-400094

वार्षिक परीक्षा-(टर्म-2)-2018-19 (पृष्ठों की संख्या-10)

कक्षाः तीसरी (3) समयः 3 घंटे

विषयः हिंदी पूर्णांक- 80

नाम- ----------

विद्यालय का नाम- ----------

कक्षा / वर्ग - ---------- अनुक्रमांक ----------

दिनांक - ----------

निरीक्षक के हस्ताक्षर ---------- -

परीक्षक के हस्ताक्षर - ----------

प्राप्तांक ---------- -

जाँचकर्ता के हस्ताक्षर ---------- -

प्रश्न-1 नीचे दिए गए गद्यांश को पढ़कर पूछे गए प्रश्नों के उत्तर लिखो-

मीरा बहन का जन्म इंग्लैंड में हुआ था। गांधी जी के विचारों का उन पर इतना असर हुआ कि वे अपना घर और अपने माता-पिता को छोड़कर भारत आ गई और गांधी जी के साथ काम करने लगीं।

आज़ादी के पाँच साल बाद उन्होंने उत्तर प्रदेश के एक पहाड़ी गाँव, गेंवली में गोपाल आश्रम की स्थापना की। उस आश्रम में मीरा बहन का बहुत सारा समय पालतू पशुओं की देखभाल में बीतता था लेकिन गेंवली गाँव के आसपास के जंगलों में बाघ जैसे खतरनाक जानवर भी रहते थे।

1. मीरा बहन का जन्म कहाँ हुआ था ? 1

_____

2. मीरा बहन किसे छोड़कर भारत आ गई थी ? 1

_____

3. मीरा बहन ने किस आश्रम की स्थापना की ? 1

_____

4. शब्दों के अर्थ लिखो- 1

असर - _____

5. विलोम शब्द लिखो- 1

पालतू - _____

प्रश्न-2 नीचे दिए गए गद्यांश को पढ़कर पूछे गए प्रश्नों के उत्तर लिखो-

अच्छे पेड़ों की क्या कमी है। नारियल के पेड़ की ही सोचो। नारियल की जटाओं को काटकर मैं मोटी डोरियाँ बना सकता हूँ और डोरियों से मैं मजबूत चटाइयाँ भी बना सकता हूँ। रस्सियों और चटाइयों को मैं शहर के बाज़ार में बेच सकता हूँ। मैं नारियल का पानी भी पी सकता हूँ। मैं नारियल की गरी खा सकता हूँ और कुछ गरी सुखाकर मैं खोपरा भी तैयार कर सकता हूँ, खोपरे को पेरकर मैं गोले का तेल निकाल सकता हूँ। गोले का तेल साबुन और कितनी ही चीज़ें बनाने के काम आता है।

1. नारियल की जटाओं से क्या बनाया जा सकता ? 1

_____

2. नारियल के पानी का क्या करते हैं? 1

_____

3. गोले का तेल किस काम आता हैं? 1

_____

4. वचन बदलो- उदाहरण- चटाई - चटाइयाँ 1

डोरी - _____

5. विलोम शब्द लिखो- 1

मज़बूत - _____

प्रश्न-3 नीचे दिए गए गद्यांश को पढ़कर पूछे गए प्रश्नों के उत्तर लिखो-

सदियों पहले अमृता नाम की एक ऐसी बहादुर लड़की थी, जिसने पूरे समाज को, पेड़ों की हिफाजत करने और उनसे प्रेम करने का संदेश दिया। अमृता जंगल के एक छोर पर स्थित एक गाँव में रहती थी। जंगल का एक पेड़ उसे बहुत प्रिय था। वह रोज जंगल में अपने प्रिय पेड़ के पास पहुँच जाती और उसके चारों ओर अपनी बाँहें डालकर खड़ी हो जाती। वह जीवन में पेड़ों का महत्त्व समझती थी। एक दिन उस राज्य के राजा ने अपने सिपाहियों को एक नया किला बनाने के लिए उस जंगल से कुछ लकड़ियाँ काटने के लिए भेजा। जब अमृता को यह पता चला तो वह जंगल की ओर दौड़ी और सिपाहियों से उन पेड़ों को न काटने की प्रार्थना करने लगी। लेकिन सिपाहियों ने उसकी एक न सुनी। जल्द ही चारों ओर एक-एक करके पेड़ कटकर गिरने लगे। अमृता ने अपने पेड़ को भी गिरते हुए देखा। वह भागकर दूसरे पेड़ों से चिपककर खड़ी हो गई। सिपाहियों ने उसे हटाने का प्रयास किया परंतु वह न हटी। तब तक सभी गाँव वाले भी पहुँच गए। सभी ने मिलकर बचे हुए पेड़ों के आगे घेरा बना लिया। आखिर हारकर सिपाहियों को वहाँ से जाना पड़ा। इस प्रकार अमृता के साहस से जंगल तबाह होने से बच गया।

1. अमृता ने पूरे समाज को क्या सन्देश दिया? 1

_____

2. अमृता को जंगल में क्या बहुत प्रिय था? 1

_____

3. राजा ने सिपाहियों को जंगल में क्यों भेजा? 1

_____

4. अमृता ने सिपाहियों से क्या प्रार्थना की? 1

_____

5. गाँव वालों ने पेड़ों को बचाने के लिए क्या किया? 1

_____

6. सही विकल्प चुनकर सही का निशान लगाओ-

1. अमृता ने पूरे समाज को सन्देश दिया? 1

क) गाँव बचाने का ☐ ख) पेड़ बचाने का ☐

ग) नदियाँ बचाने का ☐ घ) बेटी बचाने का ☐

2. अमृता जंगल में क्यों आती थी? 1

क) खेलने ☐ ख) लकड़ियाँ काटने ☐

ग) फल तोड़ने ☐ घ) अपने प्रिय पेड़ से मिलने ☐

7. विपरीत अर्थ लिखो- 2

बहादुर - _____ नया - _____

8. शब्द का अर्थ लिखो- 1

तबाह - _____

प्रश्न-4(क) नीचे लिखे वाक्यों में से हरी-भरी सब्जियों के नाम ढूँढकर लिखो- 2

1) अब भागो भी, बारिश होने लगी है। _____

2) गोपाल कबूतर उड़ा दो। _____

ख) नीचे लिखे प्रश्नों के उत्तर एक या दो वाक्यों में लिखो- 4×2=8

1. सारी मिर्चें खा लेने के बाद काबुली वाले की क्या हालत हुई होगी?

_____

_____

2. बालक बूढ़े आदमी को क्या बताना चाहता था?

3. पिंजड़ा बिना बाघ के कैसे बंद हो गया?

4. गुरूजी थैली में क्या लिए जा रहे थे?

प्रश्न-5 (क) " नीम " के पेड़ से होने वाले पाँच फायदे लिखो- 5

अथवा

" वृक्ष की उपयोगिता " विषय पर पाँच वाक्य लिखो-

ख) आफंती के बारे में पाँच वाक्य लिखो- 5

(तुम उसके कपड़ों, शक्ल-सूरत, पालतू पशु, बुद्धि के बारे में भी लिख सकते हो)

_____

_____

_____

_____

_____

_____

प्रश्न-6 (क) दिए गए शब्द के दो अर्थ लिखो- 2

उदाहरण- जल - पानी जलना

हार - _____ _____

ख) नीचे लिखे वाक्यों का मतलब लिखो- 2

1. साँप पास की झाड़ी में **गायब** हो गया।

_____

2. अब बच्चा **खतरे से बाहर** है।

_____

ग) उदाहरण के अनुसार एक ही शब्द का दो बार उपयोग करके वाक्य बनाओ- 2

उदाहरण- साँप **धीरे-धीरे** चल रहा था|

चलते-चलते - _____

पीछे-पीछे - _____

घ) कौन क्या है लिखो- 2

नर्मदा, गंगा, यमुना, कावेरी - _____

गेहूँ, बाजरा, चावल, मक्का - _____

ङ) इन कामों के लिए कहाँ जाते है? 2

जूते की मरम्मत करवाने - _____

सुराही खरीदने - _____

प्रश्न-7 क) बर्र के अलावा डंक मारने वाले दो जंतुओं के नाम लिखो- 1×15=15

_____ _____

ख) रोटी को किन दो अलग-अलग नामों से जाना जाता है?

_____ _____

ग) उदाहरण के अनुसार लिखो-

उदाहरण - रंग - रंगाई

चढ़ - _____

बुन - _____

घ) रेखांकित शब्दों के अर्थ लिखो-

1. मुझे बैंगनी रंग <u>कतई</u> अच्छा नहीं लगता। _____

2. सेठ को <u>ईर्ष्या</u> होने लगी। _____

ङ) किन-किन चीजों की महक आती है, जो खाने से जुड़ी नहीं हैं।

_____ _____ _____

च) नीचे लिखे शब्दों के मुहावरे या कहावतें लिखो-

अँधेरा - _____

आस्तीन - _____

छ) नीचे वाक्यों में से फ़ालतू शब्द छाँटकर लिखो-

एक पीला पका पपीता काट लो। _____

बेकार की फ़ालतू बात मत करो। _____

प्रश्न-8 (क) सही विकल्प पर सही(✓) का निशान लगाओ- 1×3=3

1. बिल्लियों के झगड़े का फैसला करने के लिए बन्दर उन्हें कहाँ ले गया?

क) घर में ☐ ख) सड़क पर ☐

ग) कचहरी में ☐ घ) पेड़ पर ☐

2. बड़े भाई ने किस पेड़ के नीचे अपना घर बनाया।

क) आम ☐ ख) केला ☐

ग) नारियल ☐ घ) नीम ☐

3. अवन्ती ने किस चीज़ की दुकान खोली?

क) धुलाई ☐ ख) बुनाई ☐

ग) रंगाई ☐ घ) मिठाई ☐

ख) जानवरों को उनकी बोलियों के साथ मिलान करो- 3

" जानवर "	" बोलियाँ "
बकरी	रँभाना
हाथी	मिमियाना
गाय	चिंघाडना

ग) शब्दों को शुद्ध करके लिखो- 2

बजार - _____ साईकील - _____

घ) नीचे लिखे वाक्यों में सही निशान लगाओ- (। ? !) 2

- नानी चीख उठी सांप

- अहा कितनी मीठी है

प्रश्न-9 नीचे लिखे अनुच्छेद का सुन्दर अक्षरों में सुलेख लिखो- 5

पुराने ज़माने में लोग पत्तों या पत्थरों पर लिखते थे। पेड़ की छाल का भी इस्तेमाल करते थे। खजूर के बड़े पत्ते देखें हैं? उनको छाया में सुखा लेते थे। तेल से उनको नरम बनाकर फिर उन पर कहानी लिखते थे, पर लिखते किससे? पेंसिल और पेन तो थे नहीं। पक्षी के पंख से ही कलम बना लेते या बाँस को नुकीला बना कर उससे लिखते।

_____

_____

_____

_____

_____

_____

_____

_____

Total No. of printed pages: 15

Atomic Energy Education Society

Annual Examination – 2018-19

Class : III **Time : 3 Hrs**

Subject : Mathematics **Marks : 80**

To be filled by the student

Student's Name :_____

Name of the School :_____

Class / Sec. :_____ Roll No. :_____

Date of the Examination :_____

To be filled by the teacher

Invigilator's Sign. :_____

Examiner's Sign. :_____

Marks Obtained :_____

Checker's Sign. :_____

General Instructions:

This paper consists of the following Sections:

Section-A (20 Marks)

Section-B (20 Marks)

Section-C (20 Marks)

Section-D (20 Marks)

All questions are compulsory

Section A (20 Marks)

1.Choose the correct answer and fill in the blanks. 1 x 6=6

a)_____ is the shortest month of a year.

(February , May)

b) If we add an even number to an odd number , we get an _____ number.

(odd , even)

c) The minute hand points at _____ , when it is 7 o'clock by the watch. (7 , 12)

d) 8 octopuses have _____ arms.

(64, 80)

e) There are 28 socks . _____ children can wear the socks.

(10 , 14)

f) 1 Kg of _____ will require the bigger bag .

(groundnuts , rice)

2. Do as directed. 2 x 5=10.

a) Find the secret message.

(i) ABBECSDT EOFF GLHUICJK

_____

(ii)1M2E3E4T 5M6E 7T8O9M10O11R12R13O14W

---

b) Continue the number pattern.

(i) 61 , 66 , 71 , 76 , _____ , _____

(ii) 5 , 6 , 8 , 11 , _____ , _____

c) 18 potatoes of same size weigh 1 Kg.

(i)_____ potatoes weigh 500g.

(ii)_____ potatoes weigh 3 Kg.

d) Draw the hands on the clock to show the given time.

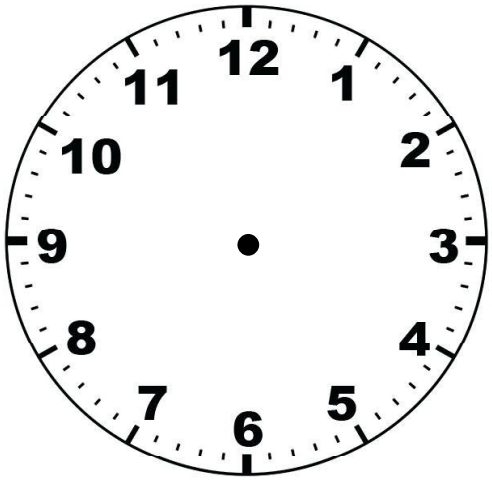

Four thirty

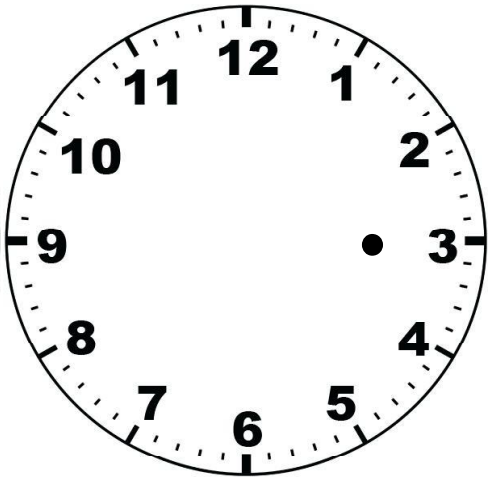

11 o'clock

e) Bhanu bought a story book for Rs.389.50. He gave a 500 rupee note to the shopkeeper. How much money will he get back with the book?

Q3. Observe the calendar and answer the following. **1 X 4 = 4**

JANUARY 2019						
Sunday	Monday	Tuesday	Wednesday	Thursday	Friday	Saturday
		1	2	3	4	5
6	7	8	9	10	11	12
13	14	15	16	17	18	19
20	21	22	23	24	25	26
27	28	29	30	31		

i) Write the day on which Republic Day falls.

_____

ii) What will be the date on the fourth Tuesday?

_____

iii) Name the days which come only 4 times in this month.

_____

iv) Colour all the Sundays of January 2019 in red.

Section B (20 Marks)

Q4. Tick the correct answer. **1 x 6 = 6**

a) Which of the following activity takes hours to complete?

i) to gulp medicine ii) to set curd iii) to grow wheat

b) Which of the following names cannot be read both forward and backward in the same way ?

i) NAMAN ii) NITIN iii)ANISHA

c) How many months in a year have 31 days ?

i) 4 ii) 6 iii) 7

d) Which of the following numbers will complete the pattern ?

6 , 12 , 18 , 24 , _____

i) 30 ii) 32 iii) 36

e) Bincy was born on 2 May, 2002. How old will she be in the year 2042?

i) 30 ii) 40 iii) 60

f) Which of the following do we use to find the weight of things ?

i) a balance ii) a ruler iii) a measuring cylinder

Q5.Answer the following questions. **2 X 5 =10**

a) Write all the even numbers between 693 and 701.

_____

b)

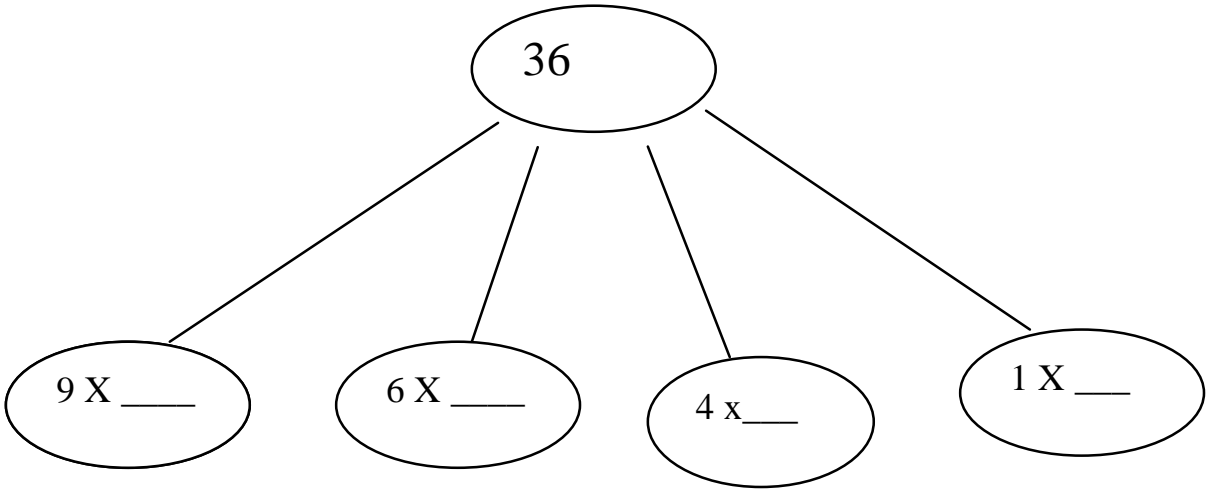

Fill in the gaps.

c) Write the names in alphabetical order.

Jagat , Jenny , Jalaj, Jack

_____

d) Complete the pattern.

(i) 32Z , 34Y , 36X, _____ , _____

(ii) ↑ , ↓↓ , ↑↑↑ , _____ , _____

e) Write the amount of money shown by the notes and coins.

(i)

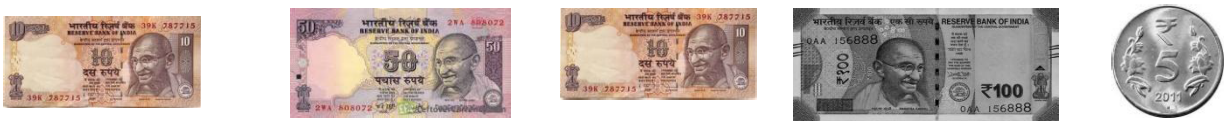

_____

(ii)

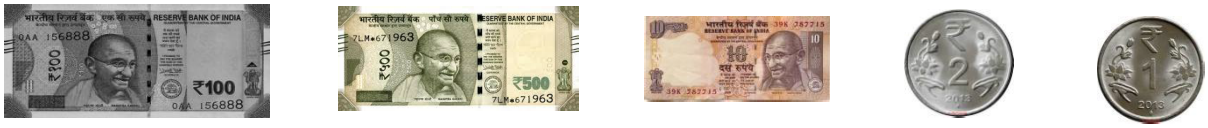

_____

Q6.Solve. **1 X 4 =4**

Read the table given below about the hobbies of students of class III.

Painting	10
Dancing	8
Music	5
Craft	15
Cycling	13
Gardening	14
Stamp collection	10
Reading	9

(i) Which is the most popular hobby?

_____

(ii) Which is the least popular hobby?

_____

(iii) How many more children like craft than reading?

_____

(iv) How many students together like gardening and stamp collection?

_____

Section C (20 Marks)

Q7. Do as directed. **1 x 4=4**

a) Kitty jumps 4 steps at a time starting from zero. A milk bowl is kept on 36th step. In how many jumps will she reach the milk bowl?

b) Given below are some festivals which we will celebrate during the year 2019.

Name of the festival	Date
Onam	September 11
Eid-ul-Fitr	June 5
RakshaBandhan	August 15
Diwali	November 7
Good Friday	April 19

Among these, which festival will we celebrate at the end of the year?

_____

c)

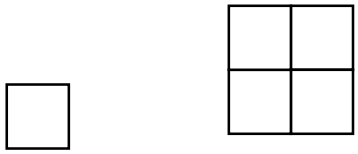

Complete the pattern.

, , _____ , _____

d) The weight of a watermelon is 4 Kg. The weight of a papaya is 1 Kg. How many such papayas can balance the watermelon?

Q8.Do as directed. **2 x 6=12**

a) Multiply by box method : 56 X 32

X		

56 X 32 = _____

b) Renu poured water 8 times with her water bottle to fill a pot. Gopu poured water 4 times with his water bottle to fill the same size pot.

(i) Whose water bottle holds more water?

_____

(ii) Renu's bottle can hold _____ (twice / half) as much water as Gopu's bottle.

c)

Subtract	Add
Rs. 4 0 6 .5 0	Rs. 2 5 5 . 5 0
− Rs. 8 7 .0 0	+ Rs. 1 0 5 . 5 0
_____	_____
_____	_____

d) Look at the price list and find out the total cost of the following.

Price List	
A toffee	Rs. 5.00
A chocolate bar	Rs.20.00
A muffin	Rs.15.00
An icecream	Rs.25.00

(i) a chocolate bar and an ice-cream.

(ii) 3 toffees and a muffin

e) A balloon seller has 30 balloons. He sells them equally among 5 boys. How many balloons will each boy get?

f) State True and False.

(i) 66 is an even number. _____

(ii) 4 + 4 + 4 + 4 + 4=5 times 4_____

(iii) An eye drop bottle holds 1 litre of medicine. _____

(iv) There can be 6 Sundays in a month. _____

Q9.Solve. **2 X 2=4**

Observe the following railway timetable of Steel Express and answer the following questions.

Distance from Howrah (in Km)	Station	Fare in Rs.
116	Kharagpur	85
156	Jhargram	95
216	Ghatsila	110
250	Tatanagar	120

i) Find the cost of 5 tickets from Howrah to Ghatsila.

ii) Find the distance between Kharagpur and Tatanagar.

Section D (20 Marks)

Q10. Fill in the blanks. **1 x 4=4**

a) _____ X 6 = 66

b) _____ X 42 =42

c) 43 ÷ _____ =1

d) _____ ÷ 25 =0

Q11.Do as directed. **2 X 6=12**

a) Pothole A gets filled with 4 jugs of pebbles.

Pothole B gets filled with 8 jugs of pebbles.

Pothole C gets filled with 16 jugs of pebbles.

(i) Which is the smallest pothole? _____

(ii) If Pothole A gets filled with 6 jugs of pebbles, then Pothole C gets filled with _____ jugs of pebbles.

b) Make a repeated pattern of your own choice.

c)

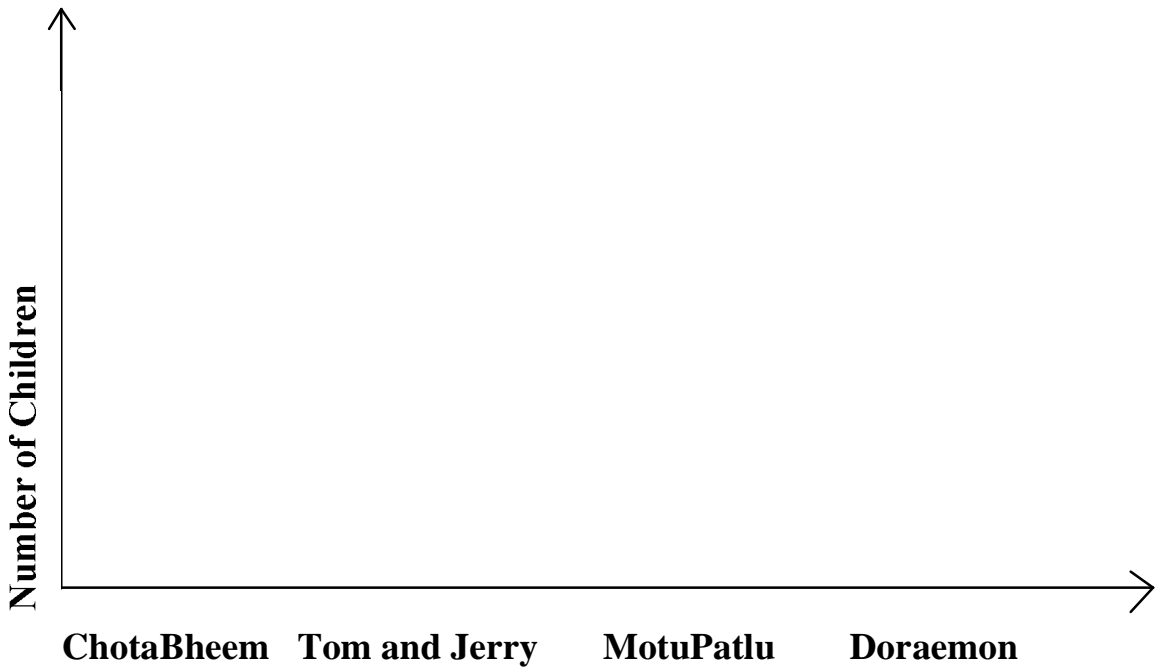

Given below are details of the children and the cartoon programme they like most. Draw faces for the following in the chart given.

= 1 child

Cartoon Programme	Number of children
ChotaBheem	6
Tom and Jerry	9
MotuPatlu	5
Doraemon	8

d) A rabbit jumps 5 steps at a time.

A horse jumps 15 steps at a time.

A kangaroo jumps 30 steps at a time.

All the animals start from the step zero.

(i) How many jumps of the rabbit is equal to two jumps of the horse ?

(ii) Which is the smallest number where all the three animals will meet ?

e) Complete the cash memo.

Cash Memo **Gupta Stationery, Ramnagar 25.02.19**		
Items	**Rate per item (in Rs.)**	**Total Cost (in Rs.)**
4 note books	15.00	_____
6 pencils	10.00	_____
5 erasers	_____	20.00
	Total	_____

f) How many bangles are there in 25 dozen of bangles?

Q12.Solve **2 X 2=4**

a) Mintu counted legs of sheep grazing in the field. There were 20 sheep in all. How many legs were there altogether?

20 times _____

=_____ X _____

= _____ legs

b)

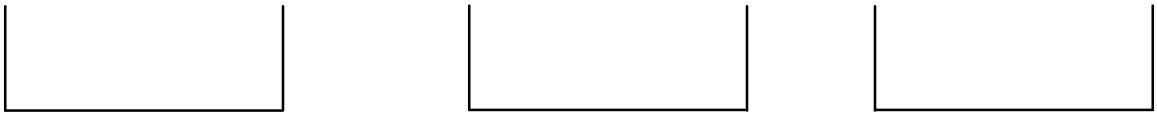

There are 24 ice-cream cups in a tray. Arrange them equally in 3 trays.

24 ÷ _____ = _____

----------***----------

No. of printed pages: 9

Atomic Energy Education Society
Annual Examination- 2018-19

Class : III **Time : 3 Hours**

Subject : EVS **Marks : 80**

To be filled by the student

Student's name :_____

Name of the School :_____

Class / Sec. :_____ Roll No. : _____

Date of Examination : _____

To be filled by the teacher

Invigilator's Sign : _____

Examiner 's Sign :_____

Marks Obtained : _____

Checker's Sign : _____

General Instructions

This paper consists of:

Section A: Observation and Reporting ---- 30 marks

Section B: Identification and Classification ---- 25 marks

Section C: Discovery of Facts ---- 25 marks

All the questions are compulsory.

Section A: Observation and reporting (30 marks)

1. Fill in the blanks with the correct words given in the brackets. (1x10=10)

a) Louis Braille belonged to _____. (England / France)

b) _____ helps to cure toothache. (clove / banana)

c) Phudgudi and Bhanate were _____. (enemies / friends)

d) A chess board has _____ squares. (64/74)

e) After a long journey of five to six days Reena's letter reached _____.

(Mumbai / Delhi)

f) _____is the cheapest means of communication. (inland letter / postcard)

g) Bhupen lived in Molan village in _____ state. (Bihar / Assam)

h) _____ is prepared with almonds and cardamom.(Kahwa/coffee)

i) The walls of houses in Rajasthan are very _____. (thick/thin)

j) Sitamma lived in a small city _____. (Guntoor / Chennai)

2. Name the following. (1x5=5)

a) A team game _____.

b) A place where bricks and clay pots are baked. _____.

c) A person who makes things from iron _____.

d) Indian player Sania Mirza plays this game _____.

e) Special type of boat used in Srinagar _____.

3. Solve the following riddles and write the name of the game. (1x2=2)

a) King, queen, ace and jack,

Fifty two of them make a pack. _____

b) Small and coloured are these balls,

To win the game you have to aim with them all. _____

4. Answer the following questions in one or two sentences. (2x4=8)

a) What do you mean by indoor games?

_____

_____

b) Write any two ways of saving water.

_____

_____

c) How do people go up in multi storeyed building ?

_____

_____

d) List any two works done in a hospital.

_____

_____

5. Write your complete postal address in the box given below. (5)

Section B: Identification and Classification (25 marks)

6. The names of some food items are given below. Write the names in the correct column. (1/2 x10=5)

(Honey, Turmeric, Fish, Corn, Meat, Lemon, Cheese, Spinach, Ghee, Mango)

Food items we get from plants	Food items we get from animals

7.

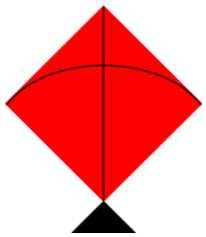

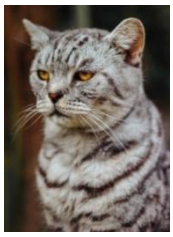

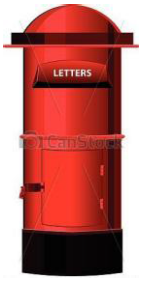

Identify the pictures and write their names. **(1x5=5)**

a) _____ b) _____ c) _____

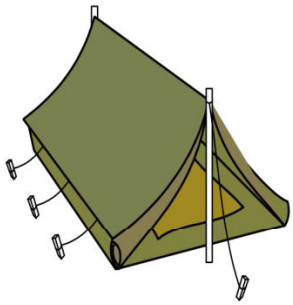

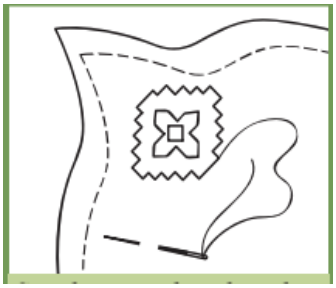

d)_____ e) _____

8. Give reason. **(2x2=4)**

a) Sieve is attached to the mouth of pipe that leads to the Tanka.

_____

_____

_____

b) Houses are made on bamboo pillars in Assam.

_____

_____

_____

9. Answer the following questions. **(2x3=6)**

a) What are the differences between a letter and a phone call?

_____

_____

_____

_____

b) Which members of Totaram's family live in the city? Why?

_____

_____

_____

_____

c) Who eats what? **Match by drawing lines** of different colours. One example is done for you.

sparrow	lizard
grass	humans
	rat
snake	goat
chapatti	grains
insects	

10. Write five sentences on 'Braille Script'. **(1x5=5)**

_____

_____

_____

_____

_____

_____

_____

Section C: Discovery of Facts (25 marks)

11. Circle the odd one. **(1x5=5)**

a) spinach	potato	egg	lady's finger
b) mango	apple	orange	milk
c) cow	bicycle	horse	goat
d) chess	stappoo	banana	Kabaddi
e) Dupatta	T-shirt	Saree	Turban

12.

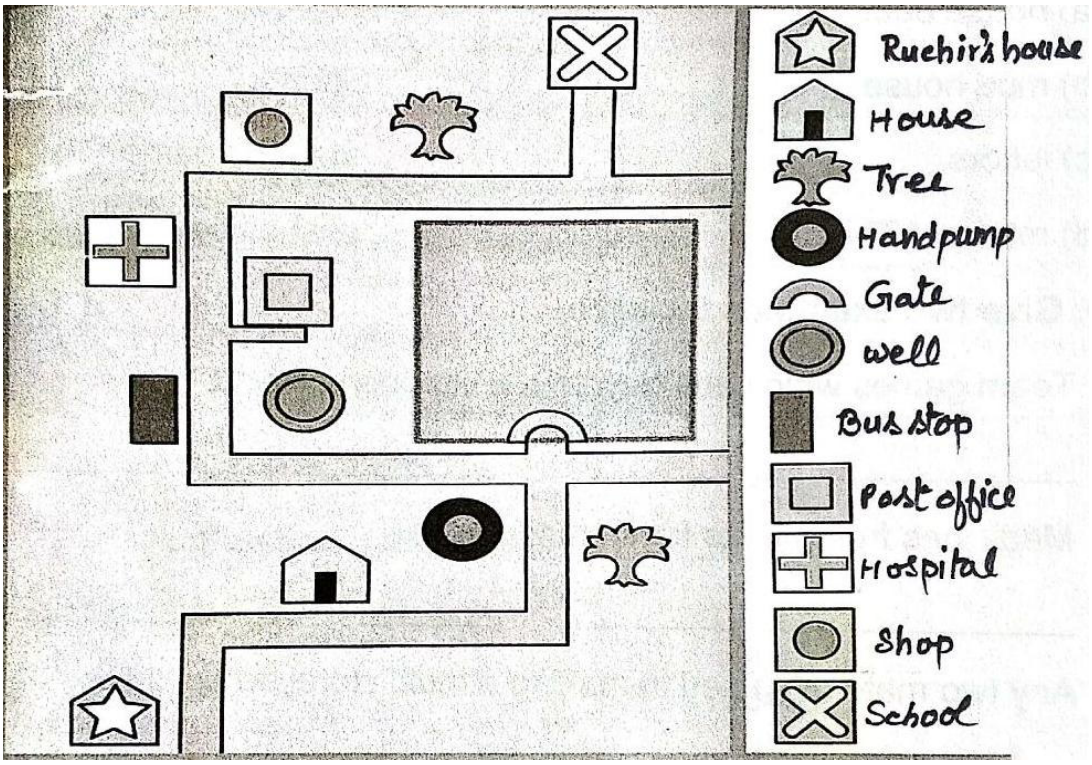

Look at the map given below and complete the following. **(1x5=5)**

a) The hand pump is near the _____. (school / house)

b) There are two _____ in the map. (trees / hospitals)

c) The school is _____ from Ruchira's house. (far / near)

d) The _____ is between the school and the hospital. (shop / hand pump)

e) The bus stop is near the _____ (well / school)

13. Answer the following questions. **(2x5=10)**

a) Write any two uses of water.

_____

_____

_____

b) What are the materials used for making houses?

_____

_____

_____

c) Why should we play games?

_____

_____

_____

d) Why are symbols used in a map?

_____

_____

_____

e) Houses in hilly area have slopping roofs. Why ?

_____

_____

_____

14. Draw a design for a dupatta and colour it. (3)

15. Draw any two roots that you eat and colour them. (1x2=2)

----------*******----------