Atomic Energy Education Society

Half-Yearly Examination (2018-19)

Class : IV **Date of Exam: 03-10-2018** **Time : 3 Hrs**
Subject : EVS **Marks : 80**

Student's Name: _____

Roll No._____ Class/Sec : _____

Invigilator's Sign: _____ Examiner's sign : _____

Checker's Sign : _____Marks Obtained : _____

SECTION-A (30 MARKS)

I. A. Fill in the blanks ` (5x1M = 5 Marks)

1. The people living in Khejadli village are called_____.

2. Insects collect _____ from flowers.

3. An _____ is a mass of land surrounded by water on all sides.

4. A _____ is a structure that is built over a road, railway, river etc . to cross from one side to another.

5. _____ is a project that tells extraordinary tales of ordinary girls.

B. Match the following: (5x1M=5Marks)

1. Trolley	Dera Gazikhan	( )
2. Goa	Marathi	( )
3. Maharashtra	Ladakh	( )
4. Anita	Konkani	( )
5. Chetandas	Muzaffarpur district	( )

C. Choose the correct answer: (5x1M=5marks)

1. The oldest _____ elephant is the leader of the herd.

(female / male)

2. _____ belongs to Bochaha village in Bihar.

(Anita / Amrita).

3. _____ protects us and our things in a

railway station. (Porter / Railway police)

4. Arrival of a new baby sister brought a change in

_____ family. (Nimmi's / Tsering's)

5. Cow dung is mixed with _____ to coat the floor.

(cement / mud)

D. Write short answers. (5 x 2M = 10 Marks)

1. What is a Vallam?

_____

_____

_____

2. How are plants useful to animals and birds?

_____

_____

_____

3. What is the Law on Child Marriage?

_____

_____

_____

4. What are floods?

_____

_____

_____

5. Who is a Coach?

_____

_____

_____

E. Some portions of the time-table for the route of the train on which Omana travelled are given below. Look at it carefully and answer the following questions: (5 x 1M= 5 Marks)

Sl.No	Station name	Arrival time	Departure time	Distance (Kilometer)	Day
1	Gandhidham	___	05.15	0	1
2	Ahmedabad	11.30	11.50	301	1
3	Vadodara	14.03	14.10	401	1
4	Surat	16.15	16.20	530	1
5	Valsad	17.23	17.25	598	1
6	Bhiwandi Road	21.10	21.12	772	1
7	Madgaon	07.35	07.45	1509	2
8	Udupi	12.06	12.18	1858	2
9	Kozhikode	17.45	17.50	2165	2
10	Trichur	21.05	21.10	2280	2
11	Ernakulam Town	22.35	22.40	2356	2
12	Kottayam	23.50	23.55	2418	2

1. From which station did the train start?

_____

2. How many minutes did the train stop at Ahmedabad station?

_____

3. On which day of the journey did the train reach Madgaon?

_____

4. At what time did the train reach Kottayam?

_____

5. How many kilometers did Omana travel by train?

_____

SECTION-B (25 MARKS)

II. A. Identify the pictures and write the names (5x1M=5Marks)

Question No.	Pictures	Names
1.	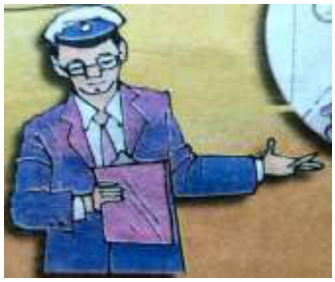	1. _____
2.	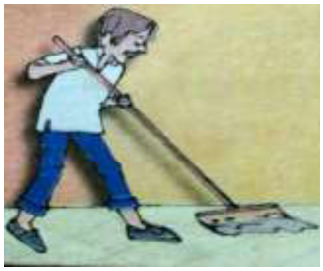	2. _____
3.	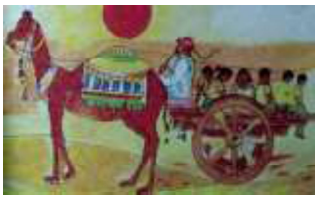	3. _____
4.	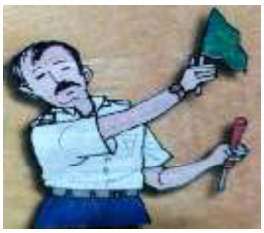	4. _____

5.	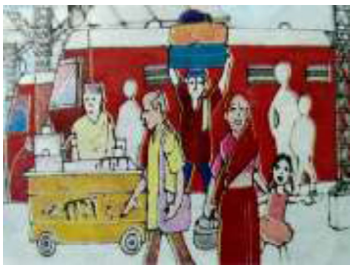	5. _____

.

B. Circle the odd one out (5x1M = 5Marks)

1. dog	frog	lizard	snake	crocodile
2. bee	ant	spider	mosquito	butterfly
3. car	cycle	bus	auto	van
4. eyes	ears	nose	hair	skin
5. tiger	panda	jackass	mountain gorilla	dinosaur

C. Answer briefly (2x1M = 2 Marks)

1. Write two differences between animals which lay eggs and animals that give birth to young ones.

Animals which lay eggs	**Animals which give birth to young ones**
1.	1.
2.	2.

2. Why was it so crowded at the door of the coach in which Omana travelled?
(1 x 2M =2Marks)

_____

_____

_____

3. Give two examples: (2 x 1M= 2 Marks)

a) Two animals used by the people to earn their livelihood:

1._____ 2._____

b) Two things that dissolve in water:

1._____ 2._____

4. Give reasons: (2 x 2 m= 4 marks)

a) Oil floats on water surface but stone sinks in it.

_____

_____

_____

_____

b) We should be careful while walking on the snow.

_____

_____

_____

_____

D. Write a short note on the game " Kabbadi." (1 x 5 M = 5 Marks)

_____

_____

_____

_____

_____

_____

_____

_____

_____

_____

SECTION-C (25 MARKS)

III. A. State whether True or False: (5 x 1M = 5 Marks)

1. Pure water is colourless. _____
2. Khejadi tree is mainly found in desert areas. _____
3. Kannauj district is in Uttarpradesh. _____
4. Madhubani design is popular in Bihar. _____
5. In the hills of Uttarakhand, is a place called 'Valley of flowers'.

   _____

B. Who am I? (5X 1M=5 Marks)

1. I make your work easy to lift or lower various things.

   I help the trolley to move across the iron rope._____
2. I am a weight lifter from Andhra Pradesh. I have won 29 medals.

   _____
3. The basket is the only home I have. I hiss to scare you. _____
4. I am an area of low land lying between hills or mountains.

   _____
5. I am a sandy place and get very less rain fall.

   People use camels or camel carts to cross me.

   _____

C. Answer in two sentences. (3x2M=6 Marks)

1. What is a tunnel?

_____

_____

2. In what ways does the Railway time-table help the common people? Mention any two uses.

_____

_____

3. Define Jungle.

_____

_____

4. Complete the table. (4 x ½ M = 2 Marks)

Work	Tools	Name of the person
1. Fitting pipes	Saw, pipes, taps	
2. Wiring	Tester, screw driver, wires	
3. Digging soil	Spade, pan	
4. Building house	Cement, bricks, sand, iron rods	

5. Draw, colour and name the flower that grows on water.

(1 x 2 M=2 Marks)

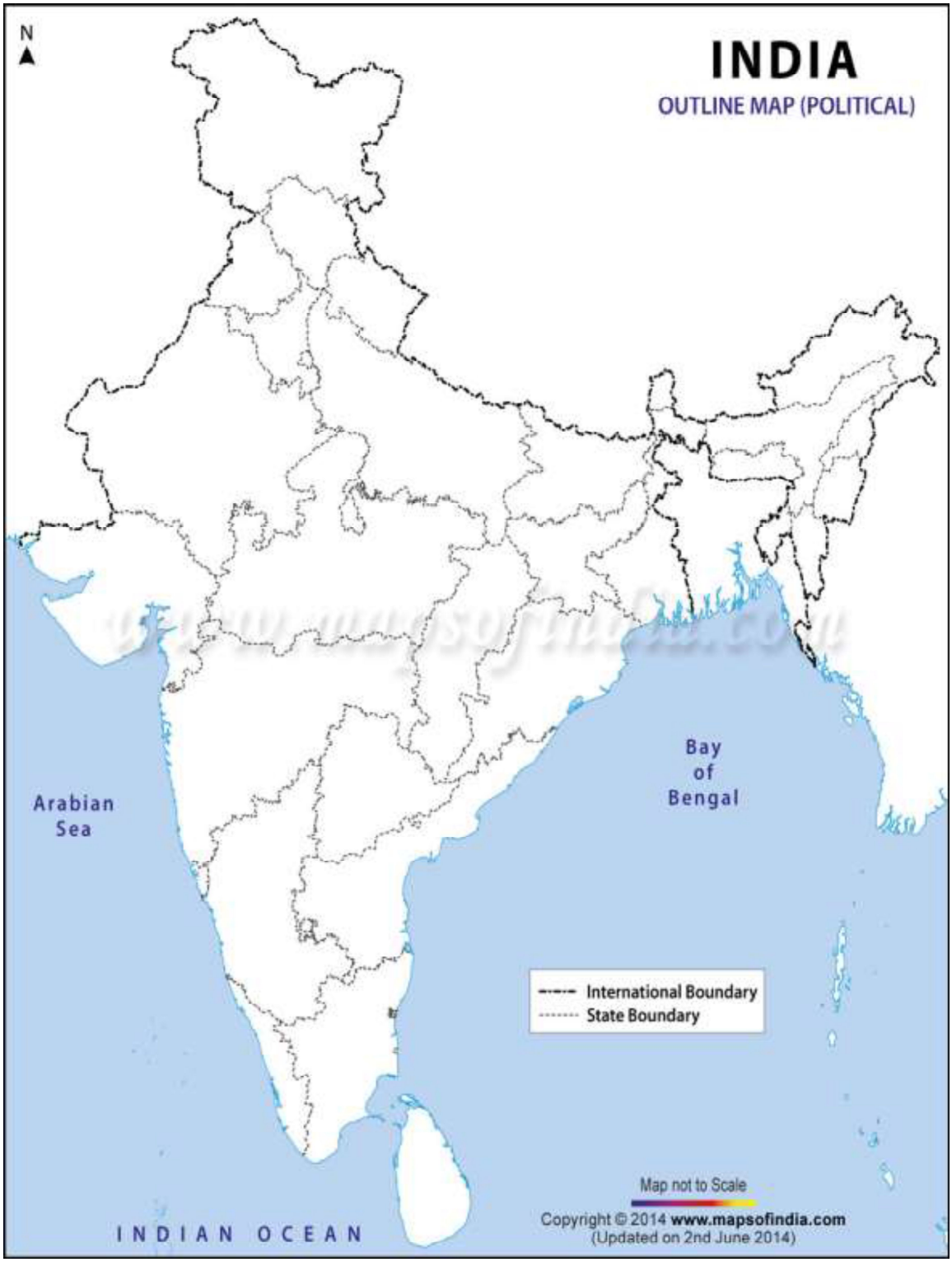

E. Locate and shade the following states on the map (5x1M=5 Marks)

Gujarat, Rajasthan, Bihar, Uttarakhand, Kerala.

Atomic Energy Education Society

Half Yearly Exam- 2018-19

Class : IV **Date of Exam: 25-09-2018** **Duration: 3 Hrs.**

Subject: English **Marks: 80**

Student's Name: _____

Roll. No.:_____ **Class/Sec:**_____

Invigilator's Sign:_____ **Examiner's Sign:**_____

Checker's Sign:_____ **Marks Obtained:**_____

READING (20 MARKS)

A) Read the passage carefully and answer the following questions. (5marks)

One day, Alice was lying under a tree listening to her sister reading a story. Suddenly, she saw a white rabbit scamper by. He had pink eyes and was wearing a blue coat. He took out a big watch from his waistcoat pocket and as he hurried away, he said, "Oh dear, I will be too late!"She thought there was something very different about this rabbit. It could talk, it wore a blue waistcoat and it carried a watch. The rabbit started running and Alice followed the rabbit. The rabbit suddenly popped down a large rabbit hole.

1) Complete the sentence: **(1)**

Alice was lying under _____

_____

2) Fill in the blanks . **(2)**

a) The rabbit had _____ eyes and wore a _____ coat.

b) The opposite of the word '**same**' from the passage is _____ .

3) Who followed the rabbit ? **(1)**

_____ ___

4) Write the word from the passage that tells us the time _____ **(1)**

_____

B) Read the passage carefully and answer the following questions. **(5marks)**

Shetty, the magician was returning home ,when all of a sudden it began to rain. It rained heavily. Shetty looked around for shelter and saw a pretty little fir tree. He ran towards it as fast as he could . Soon the rain stopped. Shetty was happy that he did not get wet.

1) Answer in one or two words : **(1x2=2)**

a) What was Shetty ? _____

b) Name the tree under which Shetty took shelter .
_____

2) Answer in one sentence: **(1)**

Why was Shetty happy ?

_____

3) Write two words that end with ' ed' from the paragraph: **(1)**

_____ _____

4) Write the synonym of the word '**beautiful'** from the paragraph : _____ **(1)**

C) Read the following passage carefully and answer the following questions. (10 marks)

Ramu and his wife Laxmi lived in a village. Ramu was a wise and kind person. Laxmi was a greedy woman. They worked hard and earned little money.When there was no work they had no food. Ramu and Laxmi moved to a nearby town in search of work. One kind old man helped Ramu to drive an auto. Now Ramu was able to earn enough money for their living. Ramu was happy with whatever he earned. But Laxmi always wanted more and more money and comfort. She was always dissatisfied in life.

i. Choose the correct words and fill in the blanks: (4)

1) Ramu and Laxmi lived in a _____
   a) Town b) village c) auto

2) Laxmi was a _____ woman .
   a) Greedy b) kind c) happy

3) The antonym of the word **'satisfied'** is _____ .
   a) Happy b) hard c) dissatisfied

4) The old man was very _____ .
   a) Kind b) unhappy c) wise

ii. Why did Ramu and Laxmi move to a nearby town ? (1)

_____

iii. Pick out any two describing words (adjectives) from the passage : (1)

_____

iv. Write words that mean the same (synonym) for the following from the passage: (2)

1. Intelligent : _____
2. A state of well being and having no pain or worries:_____

v) **Write the person whom you liked in this passage giving one reason why you liked that person.** **(2)**

_____

_____

TEXTUAL QUESTIONS: (10MARKS)

A) Answer the following questions in one or two words : **(1)**

1. Name the teacher who agreed to help Helen Keller. _____
2. Write two tools used in archery : _____

B) Say True or False : **(1)**

1. Our body clock makes us get up at the same time every day. _____
2. Is the boy in the poem,"Why" sad ? _____

C) Answer the following questions in one or two sentences. **(2 x 4 =8)**

1. Why was the fir tree sad? (Write two reasons)

_____

_____

_____

2. Who wrote the poem, 'Don't be Afraid of the Dark .'?

_____

_____

_____

3. What did Nasruddin boast about ?

_____

_____

_____

4. Write about the places where the poet wants us to run.

_____

_____

_____

CREATIVE WRITING : (10 MARKS)

A) Write five sentences about your favourite cricket player. (5)
Clue words are given below:

eight hours	practises	eats healthy food		
runs every day	batsman	Indian	outdoor	

_____

_____

_____

_____

_____

_____

_____

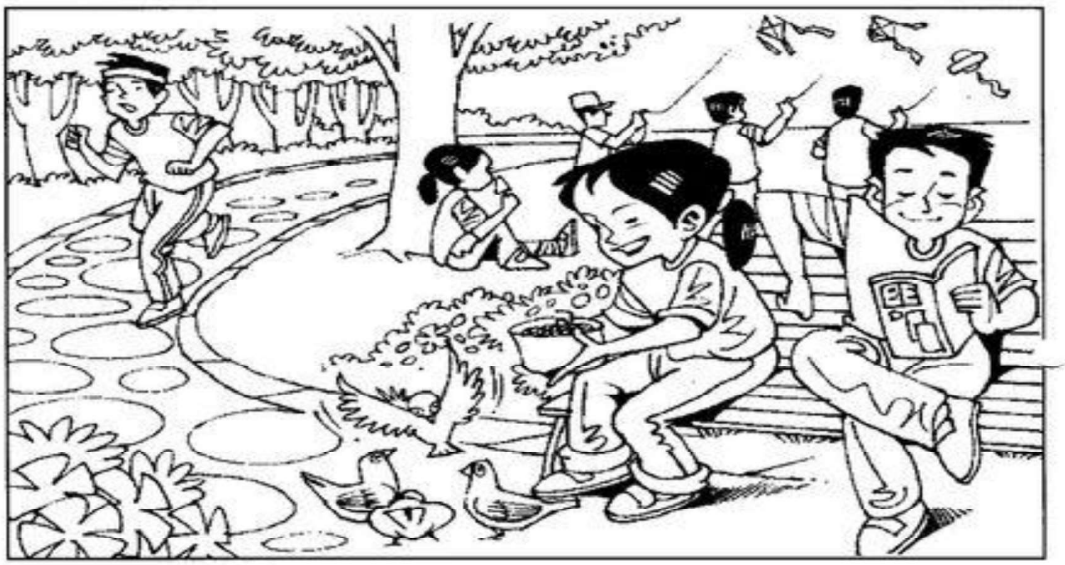

B) Write five sentences about the picture given . You may use the clue words given below : (5)

jogging	birds	flying	bench	ice-cream
park	reading	kites	feeding	eating

_____

_____

_____

_____

_____

_____

_____

_____

GRAMMAR : (15 MARKS)

DO AS DIRECTED :

1. **Complete the following sentences, choosing the right words from the brackets. (1)**

   a) There was only _____ boy who _____ the prize . (one ,won)

   b) _____ lives in jungle. (deer, dear)

2. **Write the full forms of : (2)**

a) mustn't _____ b) don't _____

3. **Fill in the blanks using 'was' or 'were' : (2)**

   a) The boys _____ playing in the park.

   b) Her dress _____ very pretty.

4. **Fill in the blanks with the correct words as shown in the example : (2)**

   Example : small smaller smallest

   _____ **lovelier** _____

   good _____ _____

5. **Rearrange the words to make a question . (1)**

   hurry is in a why he

   _____?

6. **Punctuate the given sentence : (1)**

   he said Aim at that target and shoot an arrow

   _____

7. Write the compound words : **(2)**

a) rain + bow = _____

b) sun + shine = _____

8. Write the plural of : **(2)**

leaf _____ child _____

9. Connect the pair of sentences given below using 'and' or 'but' . **(1)**

Riya plays chess .

She also plays volleyball.

_____

10. Rewrite the given sentence with the correct opposite for the underlined word . **(1)**

Reena **never** gets angry .

_____

VOCABULARY (10 MARKS)

A) Give one word for the given words : **(4)**

1. To be very inquisitive : _____
2. The goal intended to be hit : _____
3. Script used by children who cannot see : _____
4. To rest from work : _____

B) Write the antonymns for the words given below by adding – 'un' or ' im' (2)

1. pure _____ 2. safe _____

2. fair _____ 4. possible _____

C) Write the name of the game where these rules are used : (2)

1. Goal : _____ 2. LBW : _____

D) Make meaningful sentences with - (2)

1. important

_____

2. golden

_____

SPELLINGS (10 MARKS)

A) Some letters are missing in each word. Write 'ea' or 'ee' in each word . (2)

1) c ____ _____ s e 3) b r ____ _____ z e

2) m ____ _____ d o w 4) f ___ ____ r

B) Encircle the correct spelling . (2)

1. Foontan fountain foutain

2. giggle giggllee giggle

C) Make two words with 'K' sound. (1)

_____ _____

D) Put the letters in the right order to make meaningful words : (3)

1. m r a l a _____

2. f a r d i a _____

3. n e d e e l _____

E) Rearrange the words to make correct sentences. (2)

1. anyone / her hair / Helen / would / comb / not / let

_____

2. gold leaves / came / a man / stole / and / along / the

_____

HANDWRITING (5 MARKS)

Rewrite the given paragraph neatly. (5)

Swami Vivekananda says , " Get up and set your shoulder to the wheel – what is this life for? As you have come into this world , leave some mark behind. Otherwise where is the Difference between you and the trees and stones? "Problems can either make you or break you . Face life bravely."

_____

_____

_____

_____

_____

_____

_____

_____

परमाणु ऊर्जा शिक्षण संस्था

अर्द्धवार्षिक परीक्षा (संकलित परीक्षा-।) वर्ष 2018-19

कक्षा – चौथी **विषय – हिंदी** **समय -3 घंटा** **पूर्णांक-80**

नाम ..... वर्ग ..... अनुक्रमांक ..... दिनांक .....

विद्यालय का नाम .....

ह. निरीक्षक:..... ह.परीक्षक..... ह.जाँचकर्ता .....

प्राप्तांक

प्रश्न 1- पठित गद्यांश को पढ़कर प्रश्नों के उत्तर लिखो ।

गर्मी की छुट्टियाँ थीं । दोपहर के समय दिनेश घर में बैठा कोई कहानी पढ़ रहा था । तभी पेड़ के पत्तों को हिलाती हुई कोई वस्तु धम्म से घर के पीछे वाले बगीचे में गिरी । दिनेश आवाज से पहचान गया कि वह वस्तु क्या हो सकती है । वह एकदम से उठकर बरामदे की चिक सरका कर बगीचे की ओर भागा ।

"अरे, अरे, बेटा कहाँ जा रहा है? बाहर लू चल रही हैं ।" दिनेश की माँ मशीन चलाते-चलाते एकदम जोर से बोलीं । परंतु दिनेश रूका नहीं।

क) वस्तु धम्म से कहाँ गिरी ? **(1)**

उत्तर - ----------

ख) कौन सा समय था ? **(1)**

उत्तर - ----------

ग) दिनेश घर में बैठा क्या पढ़ रहा था ? **(1)**

उत्तर - ----------

घ) अर्थ लिखो । **(1)**

वस्तु - ----------

ड) वचन बदलो । **(1)**

छुट्टी - ----------

प्रश्न 2- पठित गद्यांश को पढ़कर प्रश्नों के उत्तर लिखो ।

एक था राजा । राजाजी लकदक कपडे पहनकर यूँ तो हजारों रूपए खर्च करते रहते थे, पर दान के वक्त उनकी मुट्ठी बंद हो जाती थी ।

राजसभा में एक से एक नामी लोग आते रहते थे, लेकिन गरीब, दुखी, विद्वान, सज्जन इनमें से कोई भी नहीं आता था क्योंकि वहाँ पर उनका बिल्कुल सत्कार नहीं होता था ।

एक बार उस देश में अकाल पड गया। पूर्वी सीमा के लोग भूखे-प्यासे मरने लगे । राजा के पास खबर आई ।

क) राजा कैसे कपड़े पहनता था ? **(1)**

उत्तर- ----------

ख) दान के वक्त किसकी मुट्ठी बंद हो जाती थी ? **(1)**

उत्तर- ----------

ग) राजसभा में कौन-कौन नहीं आते थे ? **(1)**

उत्तर - ----------

घ) कौन सी सीमा के लोग भूखे-प्यासे मरने लगे ? **(1)**

उत्तर - ----------

ड) विपरीत अर्थ लिखो - **(1)**

गरीब x ----------

प्रश्न 3- अपठित गद्यांश को पढ़कर प्रश्नों के उत्तर लिखो।

नदी के किनारे एक जामुन का पेड़ था। उस पेड़ पर एक बंदर रहता था। नदी में एक मगरमच्छ रहता था। बंदर हर दिन मगरमच्छ को खाने के लिए जामुन देता था। एक दिन मगरमच्छ ने जामुन ले जाकर अपनी पत्नी को दिए। जामुन खाने के बाद मगरमच्छ की पत्नी ने मगरमच्छ से कहा कि ये फल इतने मीठे हैं तो उस बंदर का दिल भी मीठा होगा, उसे मेरे खाने के लिए लाओ। मगरमच्छ बंदर को अपनी पीठ पर बिठाकर लाता है और रास्ते में सारी बात बताता है। मगरमच्छ की बातें सुनकर बंदर ने कहा मेरा दिल तो पेड़ पर है। वापस पेड़ पर चढकर बंदर ने कहा मूर्ख दिल कभी शरीर से अलग नहीं होता।

1) नदी किनारे किसका पेड़ था? **(1)**

उत्तर- ----------

2) पेड़ पर कौन रहता था ? **(1)**

उत्तर- ----------

3) नदी में कौन रहता था ? **(1)**

उत्तर- ----------

4) बंदर मगरमच्छ को क्या देता था ? **(1)**

उत्तर- ----------

5) एक दिन मगरमच्छ ने जामुन किसे दिए ? **(1)**

उत्तर- ----------

खाली जगह भरो:-

6) मगरमच्छ की पत्नी ने मगरमच्छ से कहा ये, ---------- कितने मीठे हैं। **(1)**

7) बंदर ने कहा मेरा ---------- तो पेड़ पर है। **(1)**

8) दिल कभी ---------- से अलग नहीं होता। **(1)**

9) समान अर्थ लिखो - **(1)**

पेड़ = ----------

10) विलोम शब्द लिखो - **(1)**

दिन - ----------

प्रश्न 4- नीचे लिखे प्रश्नों के उत्तर एक शब्द में लिखो।

क) कविता "मन के भोले-भाले बादल" में बादलों का रंग कैसा है ? (1)

उत्तर - ----------

ख) कौन बूँदों और लहरों से लडते हुए आगे बढ रही है ? (1)

उत्तर - ----------

प्रश्न 5- नीचे लिखे प्रश्नों के उत्तर एक वाक्य में लिखो।

क) राजसभा में सज्जन और विद्वान लोग क्यों नहीं जाते थे ? (2)

उत्तर - ----------

ख) शुरू-शुरू में पापा क्या बनना चाहते थे ? (2)

उत्तर - ----------

ग) दीपक बार-बार गेंद को अपनी क्यों बता रहा होगा ? (2)

उत्तर - ----------

घ) कविता में किसकी गुल्लक भारी है ? (2)

उत्तर - ----------

प्रश्न 6- सभी बच्चे और बडे किसी न किसी काम में माहिर होते हैं। कोई साइकिल चलाने में होशियार होता है तो कोई चित्र बनाने में तेज होता है। तुम किन-किन चीजों में माहिर हो ? (5)

1- ----------

2- ----------

3- ----------

4- ----------

5- ----------

प्रश्न 7- बरसात के बारे में पाँच वाक्यों का एक अनुच्छेद लिखो। (5)

प्रश्न 8-क) नीचे लिखे शब्दों के समान अर्थ लिखो। (2)

संसार- ---------- कोशिश - ----------

ख) नीचे लिखे मुहावरों का वाक्यों में प्रयोग करो। (2)

कलई खुलना - ----------

नाक-भौंह सिकोड़ना ----------

ग) जिस इमारत में तीन मंजिलें हों, उसे तिमंजिली इमारत कहते हैं। (2)

बताओ, इन्हें क्या कहेंगे ?

जिस मकान में दो मंजिलें हों - ----------

जिस जगह पर चार राहें मिलती हों - ----------

घ) नीचे लिखी चीजों की विशेषता बताने वाले शब्द लिखो। (2)

उदाहरण - भडकीली अचकन

---------- दोस्त ---------- पोशाक

ड) उदाहरण के अनुसार खाली जगह में सही शब्द लिखो। (2)

राजा - रानी

नाना ---------- दादा ----------

च) पानी बरसने की कुछ आवाजें लिखो। (2)

जैसे - झर-झर

---------- ----------

छ) अधूरे वाक्य को पूरा करो। (1)

पापा के पास जवाब हमेशा तैयार होता था। ऐसा लगता है कि पापा ----------।

झ) सरकंडे से क्या-क्या बनता है ? (2)

---------- ----------

प्रश्न 9- अशुद्ध शब्दों को शुद्ध करो। (4)

अशुद्ध	शुद्ध
अधीकार	----------
भुकंप	----------
हिंदुसतान	----------
राजकोश	----------

प्रश्न 10-वाक्य शुद्ध करो। (2)

क) कुत्ता बनना कठिन काम है बडा।

उत्तर- ----------

ख) स्कूटर के साथ चली गई गेंद कहीं।

उत्तर- ----------

प्रश्न 11-अधूरे शब्दों को पूरा करो। (2)

अच-----न तूफा------

प्रश्न 12- तुक मिलाओ - (2)

छाया ---------- रंगीला ----------

प्रश्न13- क) पापा के पापा को दादा कहते हैं। इन्हें तुम अपने घर में क्या कहकर बुलाओगे ? (2)

पापा की बहन ---------- माँ की बहन ----------

ख) समान अर्थ वाले शब्द लिखो। (2)

नौका - नाव, नैया

बादल - ---------- ----------

प्रश्न14- मिलती-जुलती आवाज वाले शब्द लिखो। (4)

उदाहरण - झूठा - जूठा

घडा - ---------- खोल - ----------

धूम - ---------- राज - ----------

प्रश्न15- नीचे ऐसे शब्द दिए गए है जिनके दो-दो अर्थ हैं। इनका प्रयोग करते हुए दो वाक्य बनाओ। **(2)**

उदाहरण - "पूर्व" शब्द के दो अर्थ हैं।

पूर्व - एक दिशा पूर्व - पहले

जल - 1- ----------

2- ----------

प्रश्न16- सुलेख लिखो। **(5)**

तिब्बत की हवा में नमी बहुत कम है। इस वजह से यहाँ बरसात और बर्फबारी कम होती है। खुष्क मौसम में पेड़-पौधे बहुत नहीं होते हैं। तिब्बत का पूर्वी भाग ही ऐसा है जहाँ घने जंगल पाए जाते हैं। उन जंगलों में पेड़-पौधों, पशु-पक्षियों की दुर्लभ किस्में मिलती हैं।

Total No. of printed pages: 10

Atomic Energy Education Society

Half-Yearly Examination – 2018-19

Class: IV **Date of Exam: 26-09-2018** **Duration : 3 Hrs**

Subject : Mathematics **Marks : 80**

Student's Name: _____

Roll No._____ Class/Sec: _____

Invigilator's Sign: _____ Examiner's sign : _____

Checker's Sign : _____Marks Obtained : _____

General Instructions:
This paper consists of the following Sections:
Section-A (20 Marks)
Section-B (20 Marks)
Section-C (20 Marks)
Section-D (20 Marks)
All are compulsory.

Section A (20 Marks)

I. Choose the correct option. (6 x1= 6)

1. Which of this is a face of a brick? ( )

a. 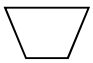 b. 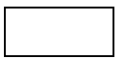 c. 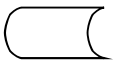

2. The Qutub Minar is 72___ high. ( )

a. Millimetre b. Kilometre c. metre

3. There are three old cave paintings. Choose the oldest one. ( )

a. 5400 years old b.1000 years old c.150 years old

4. The time shown by the clock is 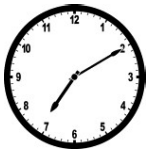 ( )

a. 7:02 b.2:35 c.7:10

5. In a 12-hour clock, each time comes _____ ( )

a. once b. Twice c. thrice

6. What will the 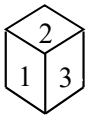

box look like in the open form. ( )

a.
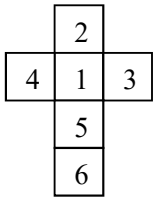

b
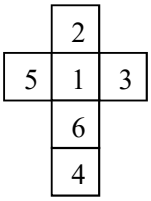

c.
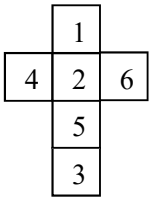

II. Answer the following questions as directed. (5×2=10)

A. i) Draw the shape of a brick showing three of its faces.

ii) A brick has _____ faces in all.

B. Draw the following in the box given,

i) Front view of railway track. ii) Side view of a shoe.

C. Fill in the gaps.

a) One hundred thousand in figures (numeral): _____

b) In 1500 metres race people run _____Km

D. Write the time.

a) By 24-hour clock , 2 O'clock in the afternoon: _____

b) By 12-hour clock , 17:30 hours: _____

E. Name two places where 24 hour clock is used

a) _____ b) _____

III. Solve the following. (2×2=4)

a. Arnav had one litre water bottle. He drank 150 ml of water. His friend Khushi drank 300ml of water. How much water was left in the bottle?

b. Fill in the gaps

i. **1 0 0** ml + _____ ml + _____ ml = 1 Litre

ii. **4 5 0** ml + _____ ml + _____ ml = 1 Litre

Section – B (20 Marks)

I. Choose the correct option and fill the gaps. (6×1=6)

1. The shape of a brick is _____ (cube, cuboid, cylinder).
2. Two times _____ ml is equal to **1** Litre. (500, 250, 1000).
3. The distance 7 m 52 cm is nearly equal to _____

   (7 metres, 7 and half metres, 8 metres).

4. 1 Litre has _____ ml in it. (1000, 100, 500).
5. The shape 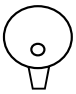 shown here is the top view of _____

   (a funnel , an egg).

6.

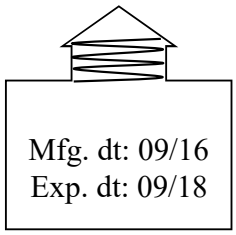

Observe the medicine bottle,

   Would it be safe to take the medicine in

   the month of November 2018? (Yes or No)

   Ans. _____

II. Do as directed (5×2=10)

1.

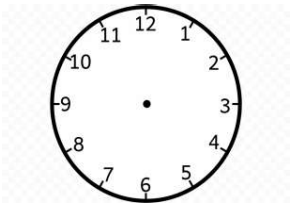

Draw the hands to show the given time & write the time in the box.

   20 minutes after 6 O'clock:

2.

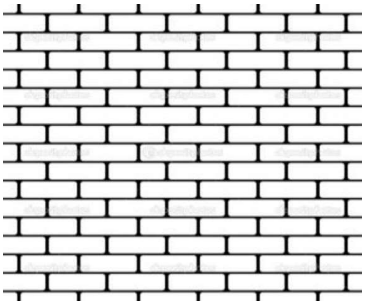

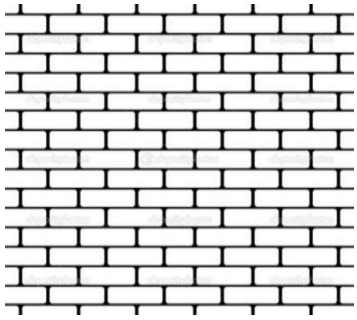

In the given wall pattern below,

   i) Draw a Jaali Pattern and shade. ii) Draw a Jharoka pattern and shade.

3.

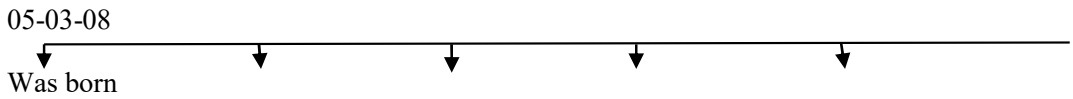

Mark the dates in correct order in the given **TimeLine.**

5 September 2008	She ate banana
5 March 2008	Muniya was born
2 February 2009	She started walking
15 September 2008	She got her first tooth
10 November 2008	She sat up

4.

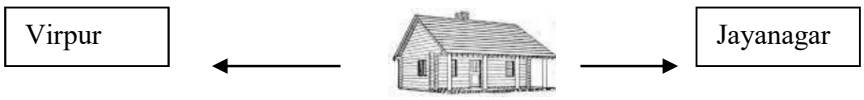

Suma and Prema are sisters. Suma goes to Virpur which is 220 km from their house and Prema goes to Jayanagar which is 190 km far from their house in the opposite direction. How far are the sisters from each other?

Ans :_____

5.

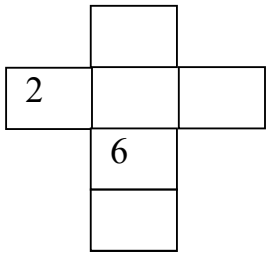

Fill in the box with correct number.

III. Solve the following: (2×2=4)

i)

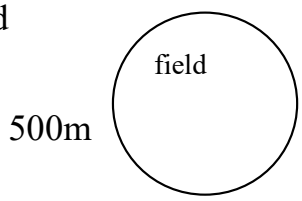

How many rounds must Devi Prasad run around the field to complete 3km?

_____

ii) One day he got tired after running 9 rounds.

So, the distance ran by him was _____ Km and _____ m.

Section- C (20 Marks)

I. Fill in the gaps. (4×1=4)

1) 10000 + 5000 + 200 + 70+3 = _____ (write the numeral)

2) 50 times 100 is equal to _____.

3) A bus takes 15 minutes to refill its diesel tank. Two buses will take about _____ minutes.

4) There are 5 sections in class **IV** with following number of students:
41, 38, 32, 34, 30

The total number of students is _____.

II. Solve the following: (6×2=12)

1. Find the sum of 4m97cm and 15m5cm?

2. I gave 5 toffees each to five of my friends and 4 toffees were left with me. How many toffees did I have?

3. The ticket-price of Double-decker boat is Rs. 50 for each. One group of children went for the Double-decker trip. They paid Rs.450 in total. How many children went for the trip?

4. Multiply using box method 56× 34

Ans: _____

5. Find the total value?

2 notes of 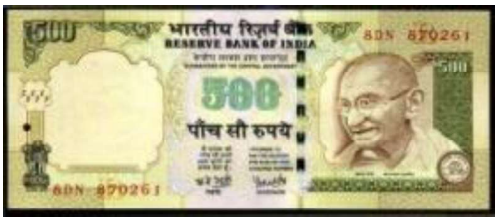

8 coins of 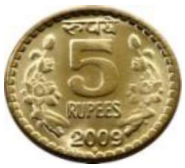

4 notes of 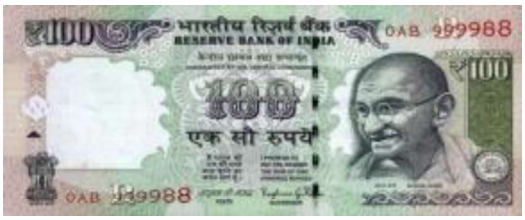

Total Value : _____

6. Make four <u>3-digit</u> numbers using numbers 5, 2 and 9.

_____ , _____, _____, _____

III. Solve (2×2=4)

During festivals the cost of some products increases. Here is a list of food items during ordinary days and festival days.

Product	Price on an ordinary day	Price on a festival
Sugar	Rs.45 per kg	Rs.52 per kg
Dal	Rs.90 per kg	Rs.100 per kg
Jaggery	Rs.150 per kg	Rs.180 per kg

a) Jagan bought 25kg sugar on an ordinary day and sold all of it on a festival day. How much did he earn?

b) Kavya bought half a kg jaggery on a festival day. If she had bought the same on an ordinary day, **how much less money** would she have paid?

Section D (20 Marks)

I. Choose the correct options: (4×1=4)

1. _____ times 100mL makes one Litre. (100 / 10)
2. 180 days after 20/01/17 will be _____ (June 2017 / July 2017)
3. Which pair adds to make more than 500? _____ (401and 99 / 361 and 152)
4. _____ weeks make 21 days. (4/3).

II. Find the answer for the following: (6×2=12)

1. A brick is 20 cm long. Muniya wants to make a wall of 1 metre long. How many bricks will she need to put in a line?

2. Naresh has to take 3 injections a day for 4 days. Each injection takes 5ml medicine. How much medicine will he take in all four days?

3. The cost of 1000 bricks is Rs 1400. Find the cost of 500 bricks.

4. How long will it take for a minute hand to move from?

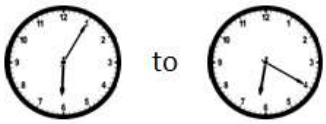

_____ minutes

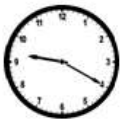

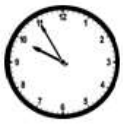

_____ minutes

5. Kiran bought 1 kg plastic for Rs.14 and sold it for Rs.20.How much does she earn on selling 23 kg plastic ?

6. Sohanlal runs a tea shop. For making a glass of tea he uses 25 ml of milk. One day he made 50 glasses of tea.

   (i) He used _____ ml of milk.

   (ii) It is _____ (more /less) than 1 litre of milk by _____ ml.

III.Find the solution. (2×2=4)

i) How will you measure exactly 3 Litres of milk using 5L and 4L jars only ?

_____

_____

_____

_____

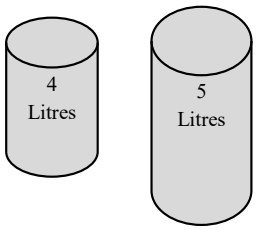

ii) 125 children attended the party. Each child got 2 chocolates and 1 banana. 17 children did not take bananas. How many chocolates and bananas were distributed?

* * *